READING TEMPERATURE

Name _____

Score _____

TM:09

What is the temperature read in each thermometer?

1)

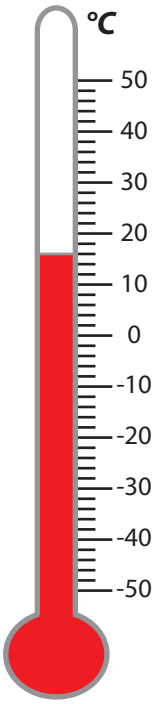

2)

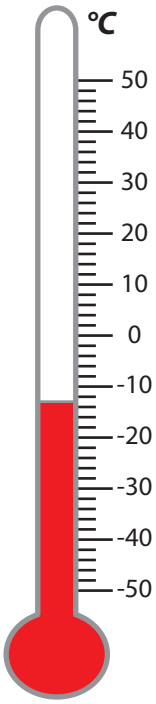

3)

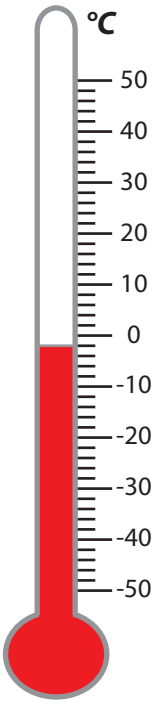

4)

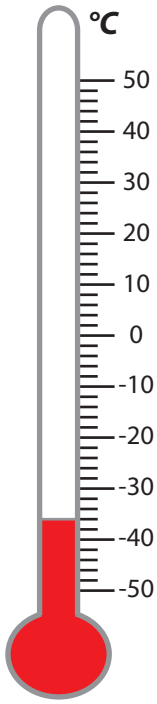

5)

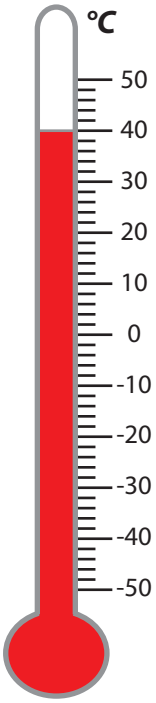

6)

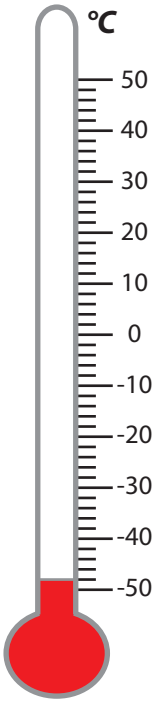

7)

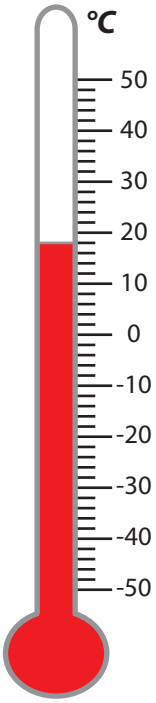

8)

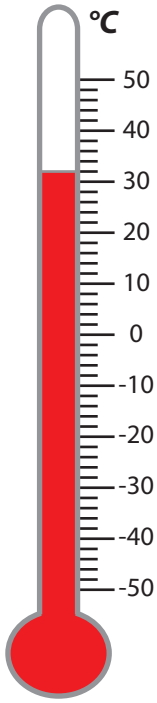

READING TEMPERATURE

Name _____

Score _____

Answer key

TM:09

What is the temperature read in each thermometer?

1)

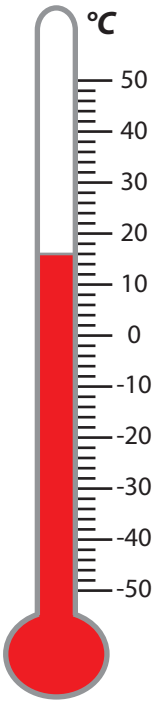

16 °C

2)

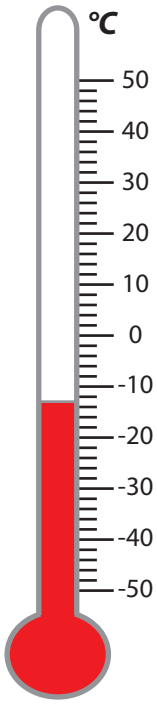

-13 °C

3)

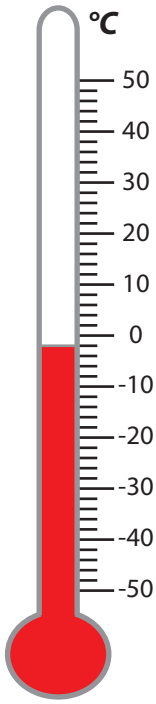

-2 °C

4)

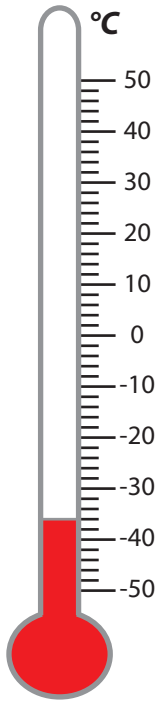

-36 °C

5)

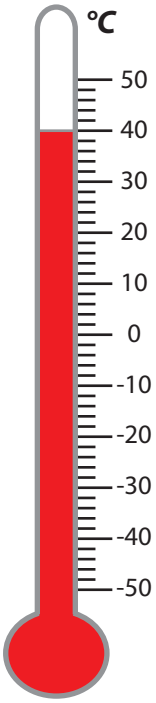

40 °C

6)

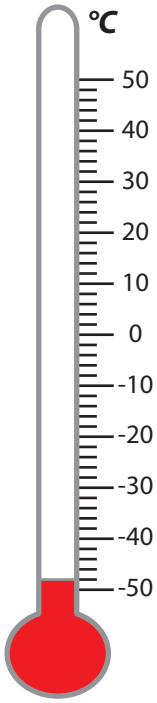

-48 °C

7)

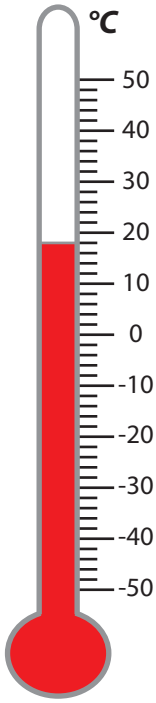

18 °C

8)

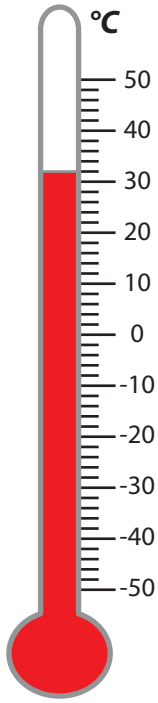

32 °C