Measuring Capacity

Name _____

Score _____

MC:35

Use the readings given below to shade each cylinder.

1)

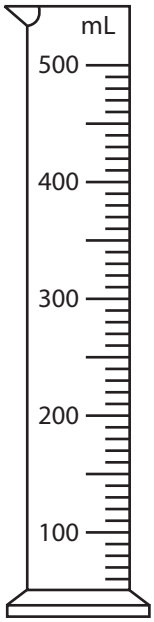

290 mL

2)

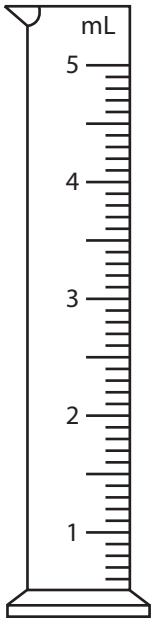

4.3 mL

3)

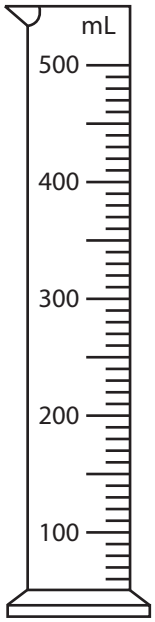

500 mL

4)

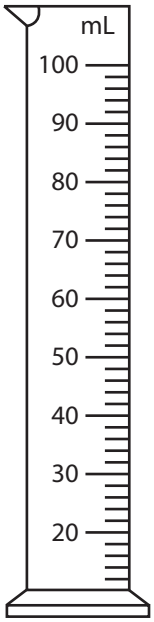

76 mL

5)

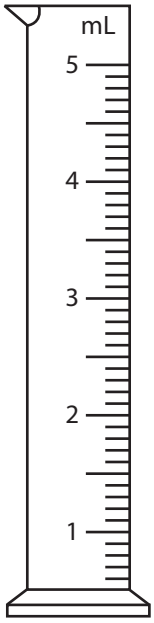

3.1 mL

6)

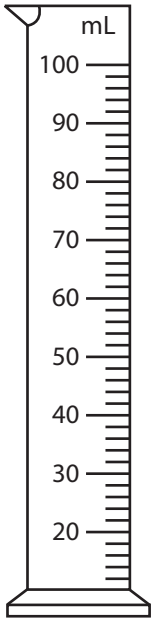

52 mL

7)

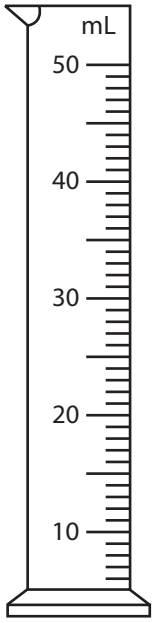

48 mL

8)

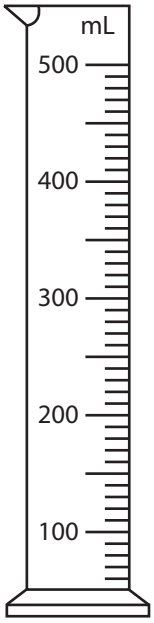

365 mL

Measuring Capacity

Answer key

Name _____

Score _____

MC:35

Use the readings given below to shade each cylinder.

1)

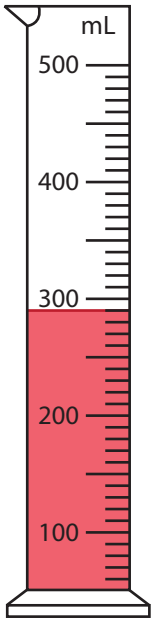

290 mL

2)

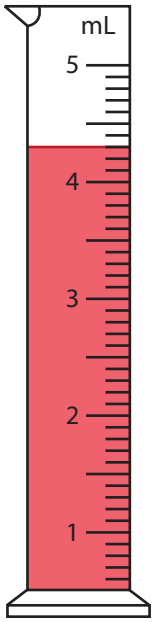

4.3 mL

3)

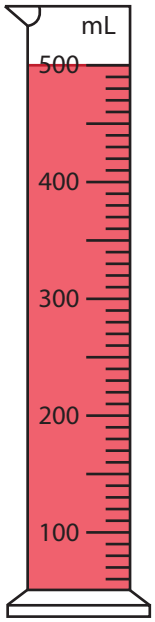

500 mL

4)

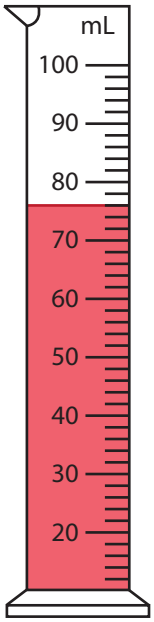

76 mL

5)

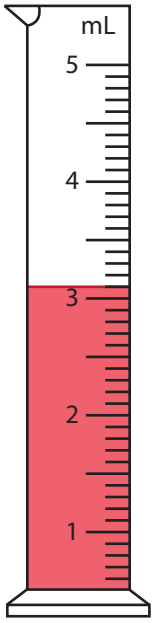

3.1 mL

6)

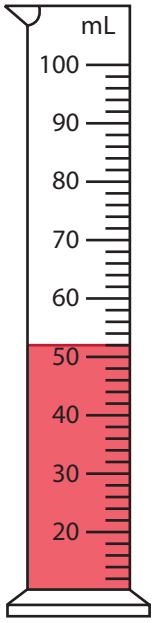

52 mL

7)

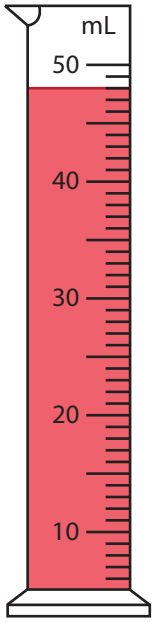

48 mL

8)

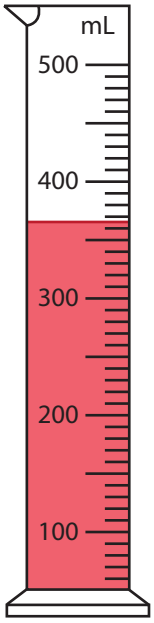

365 mL