Measuring Capacity

Name _____

Score _____

MC:34

Use the readings given below to shade each cylinder.

1)

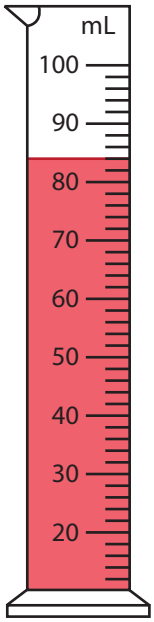

84 mL

2)

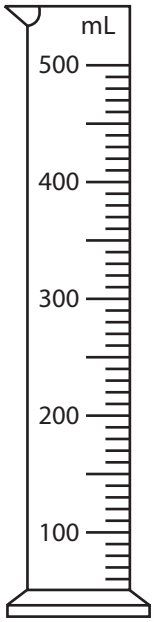

420 mL

3)

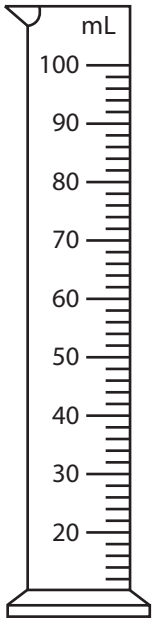

99 mL

4)

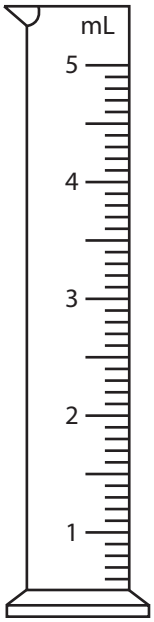

3.6 mL

5)

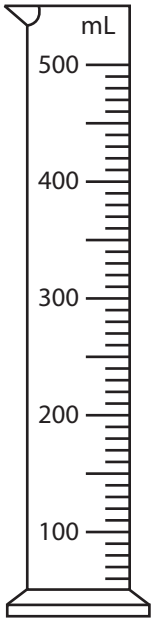

325 mL

6)

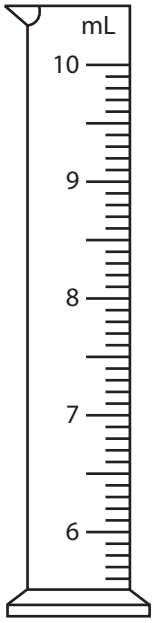

7.9 mL

7)

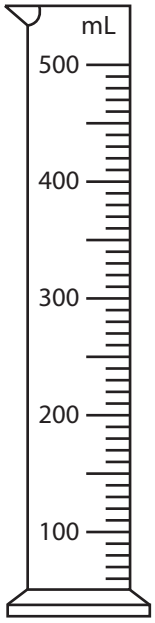

160 mL

8)

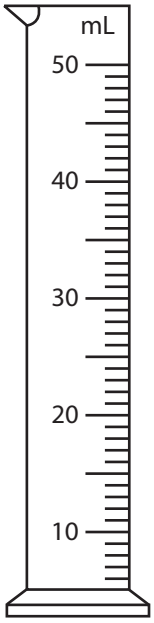

12 mL

Measuring Capacity

Answer key

Name _____

Score _____

MC:34

Use the readings given below to shade each cylinder.

1)

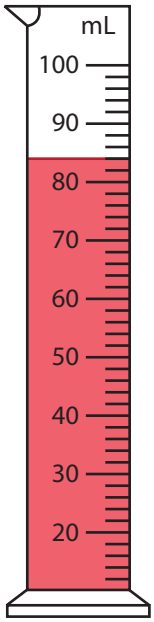

84 mL

2)

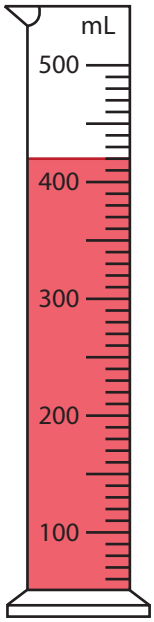

420 mL

3)

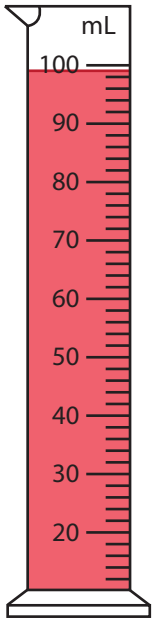

99 mL

4)

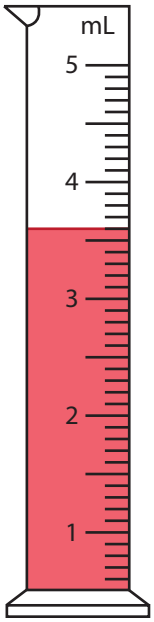

3.6 mL

5)

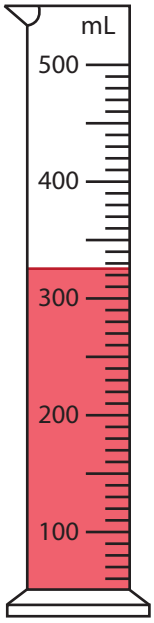

325 mL

6)

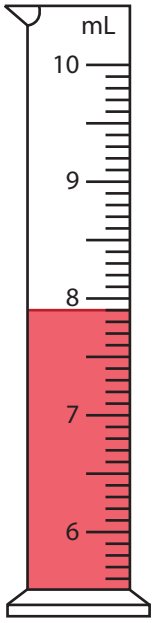

7.9 mL

7)

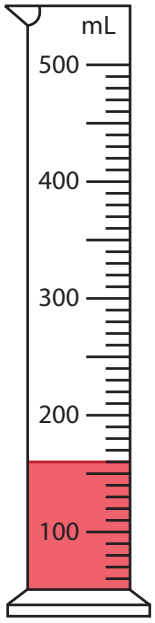

160 mL

8)

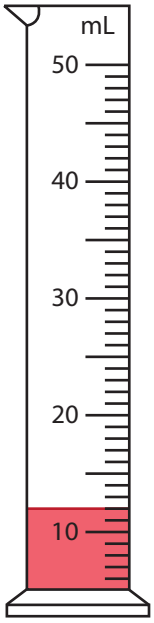

12 mL