READING TEMPERATURE

Name _____

Score _____

TM:08

What is the temperature read in each thermometer?

1)

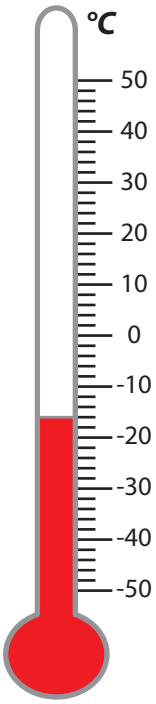

2)

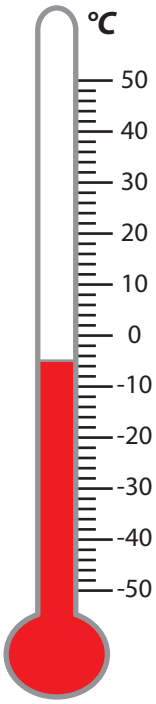

3)

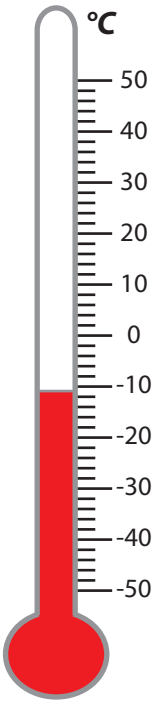

4)

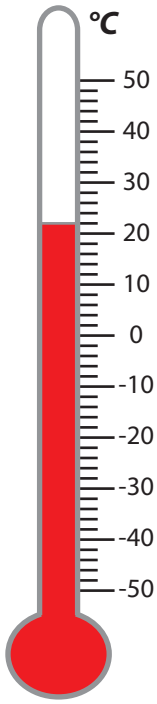

5)

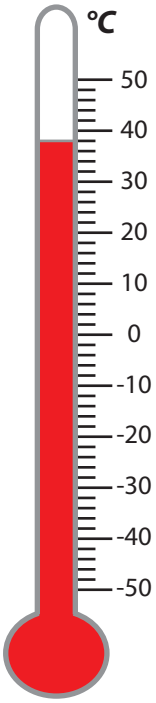

6)

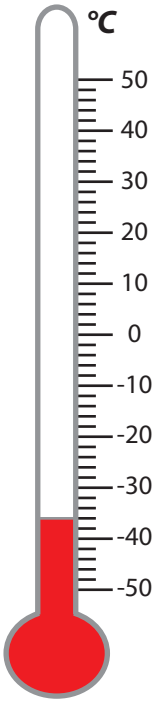

7)

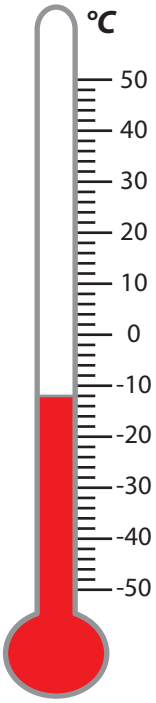

8)

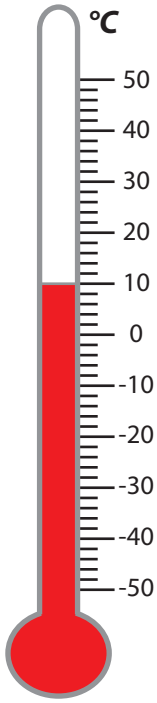

READING TEMPERATURE

Name _____

Score _____

Answer key

TM:08

What is the temperature read in each thermometer?

1)

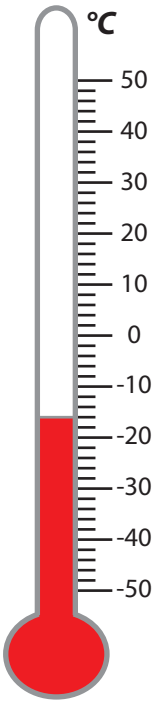

-16 °C

2)

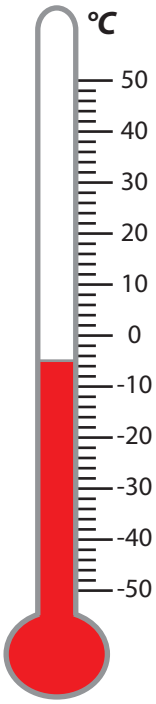

-5 °C

3)

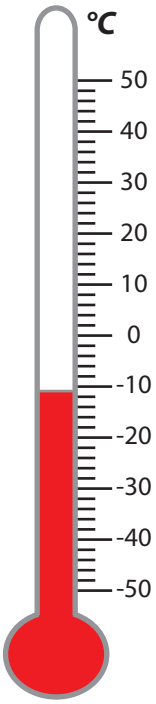

-11 °C

4)

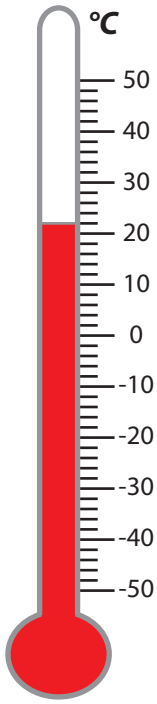

22 °C

5)

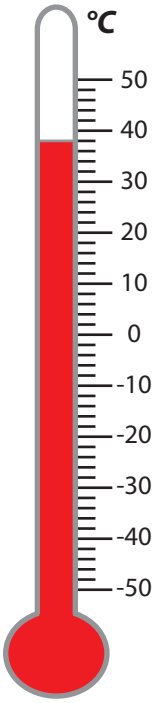

38 °C

6)

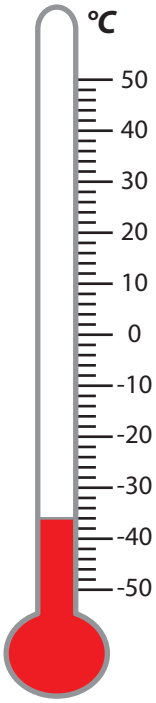

-36 °C

7)

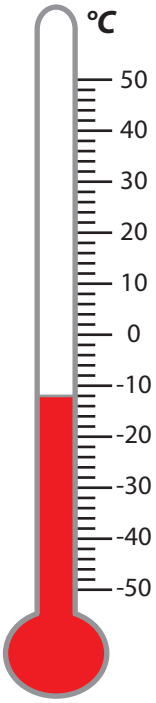

-12 °C

8)

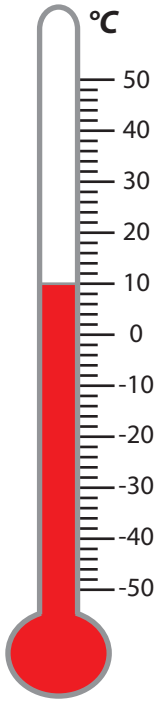

10 °C