TALLY - COUNTING OBJECTS

Name _____

Score _____

TS06

Count the number of objects and represent them using tally marks. Write the equivalent numbers.

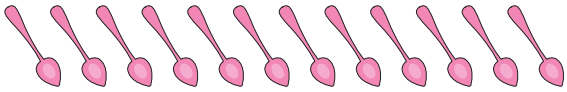		
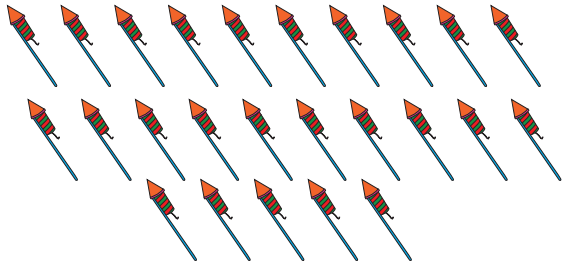		
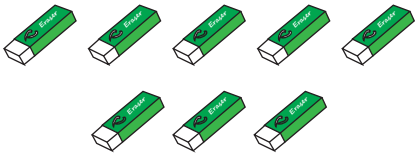		
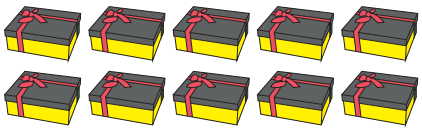		
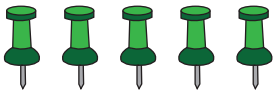		
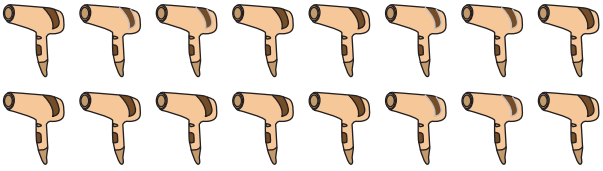		

TALLY - COUNTING OBJECTS

Name _____

Score _____

Answer key

TS06

Count the number of objects and represent them using tally marks. Write the equivalent numbers.

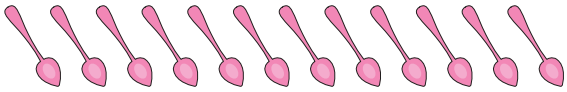	𝍸 𝍸 II	12
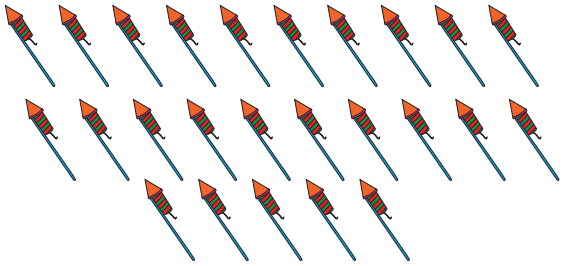	𝍸 𝍸 𝍸 𝍸 𝍸	25
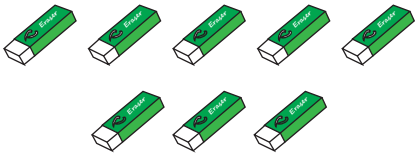	𝍸 III	8
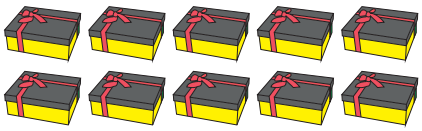	𝍸 𝍸	10
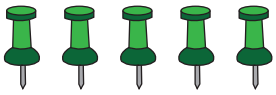	𝍸	5
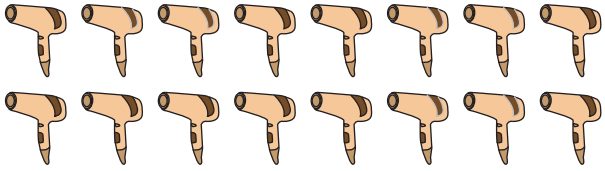	𝍸 𝍸 𝍸 I	16