Heavy vs Light

Name _____

Score _____

BMS:I:22

Number the objects from heaviest to lightest.

1)

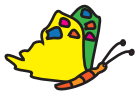

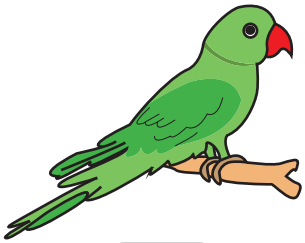

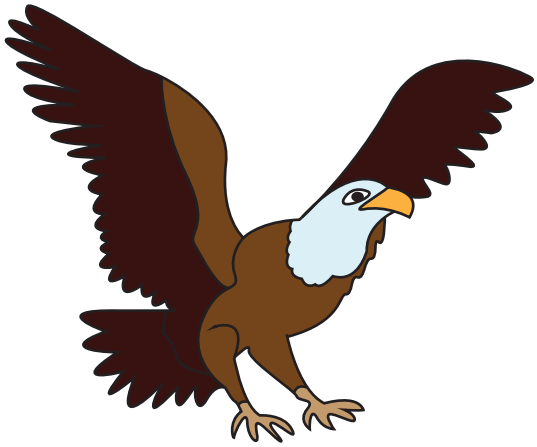

2)

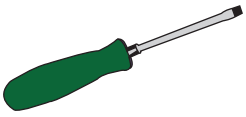

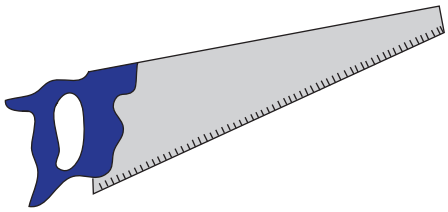

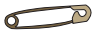

3)

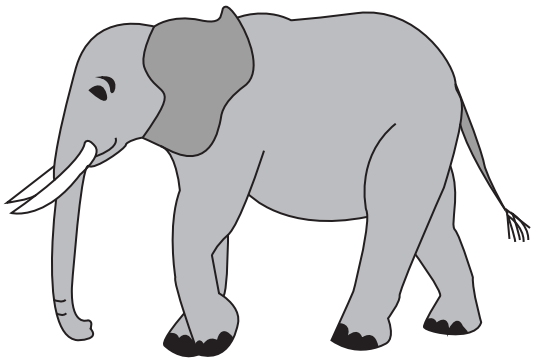

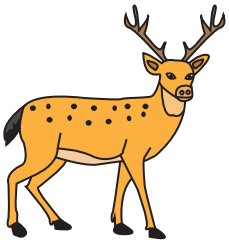

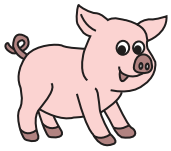

Heavy vs Light

Answer key

Name _____

Score _____

BMS:I:22

Number the objects from heaviest to lightest.

1)

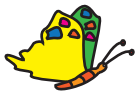

3

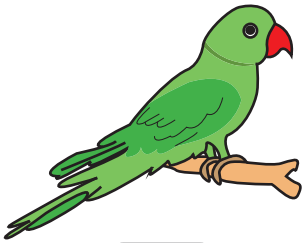

2

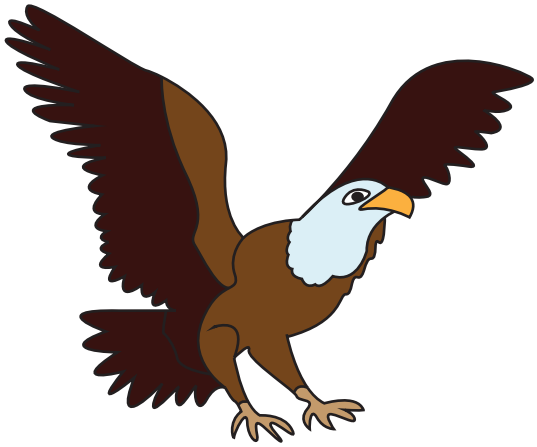

1

2)

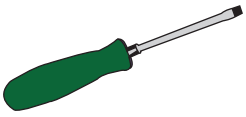

2

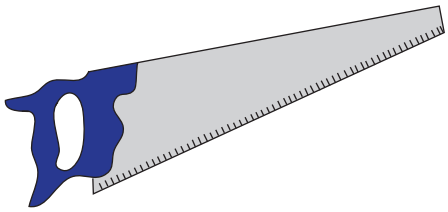

1

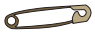

3

3)

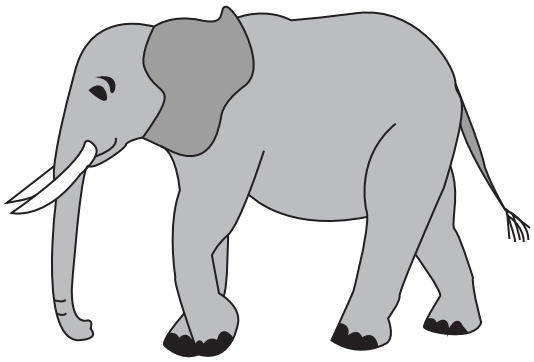

1

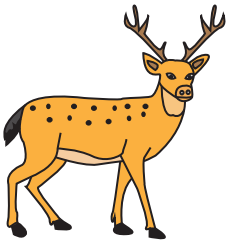

2

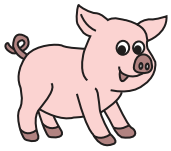

3