Big vs Small

Name _____

Score _____

BMS:I:04

Number the shapes from biggest to smallest.

1)

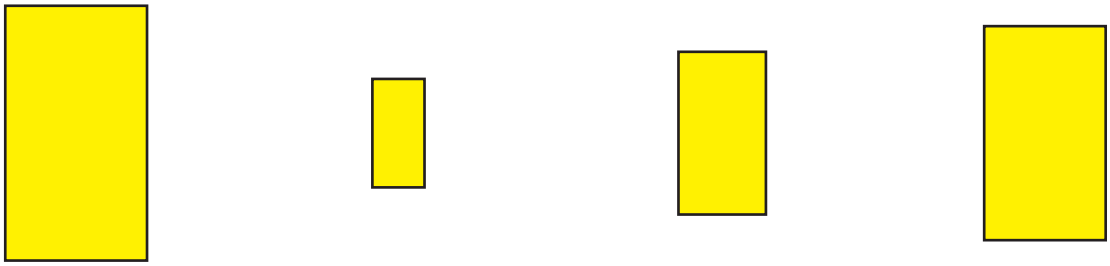

2)

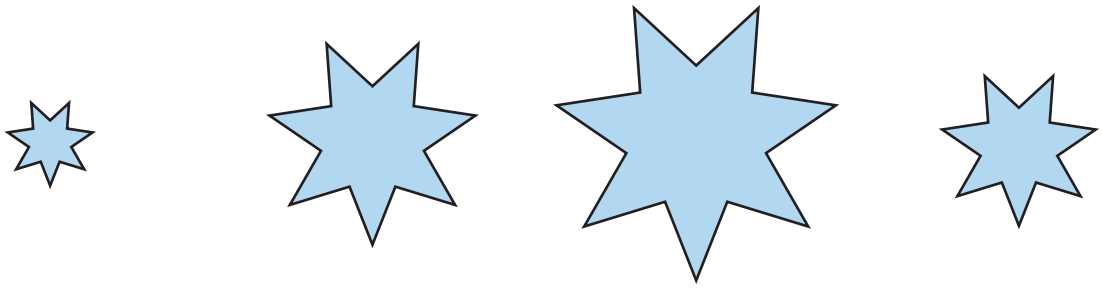

3)

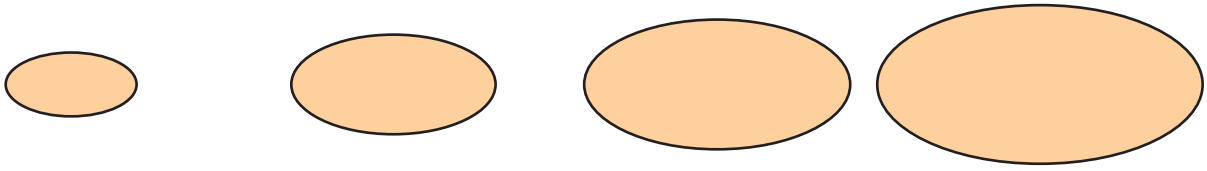

4)

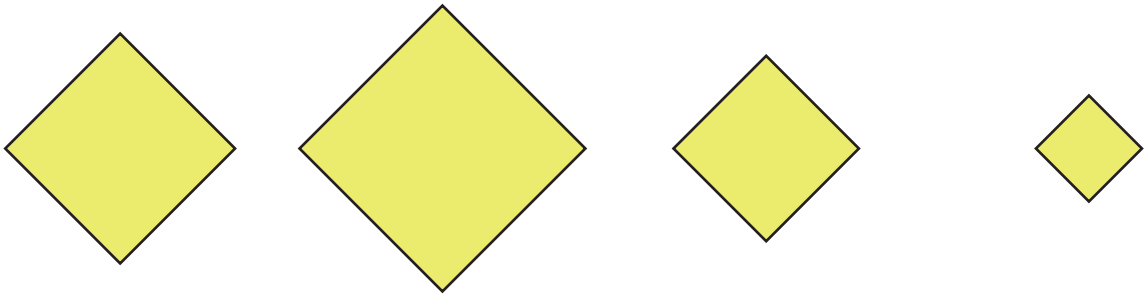

5)

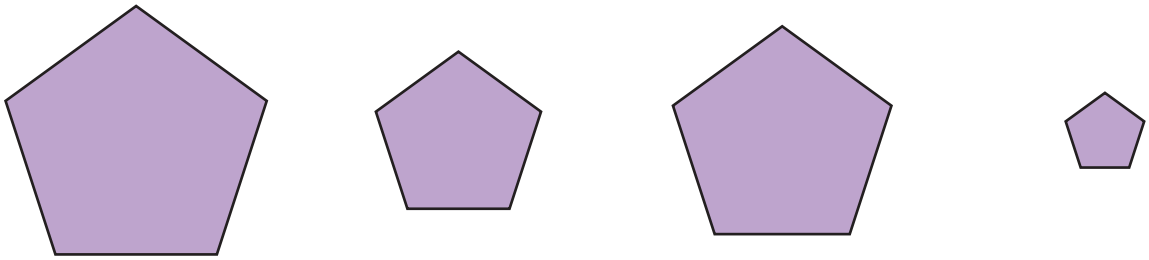

Big vs Small

Name _____

Score _____

Answer key

BMS:I:04

Number the shapes from biggest to smallest.

1)

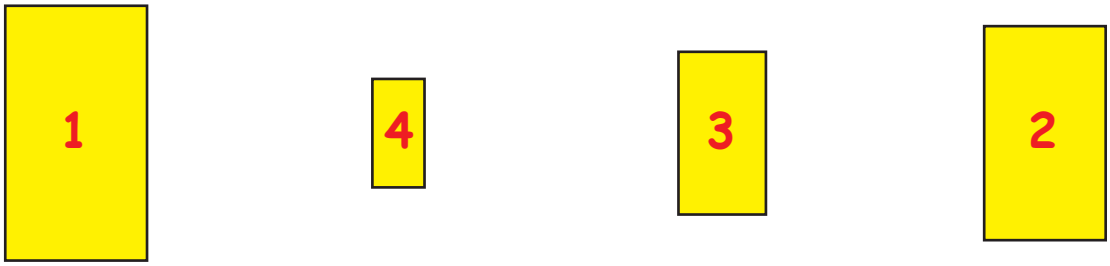

2)

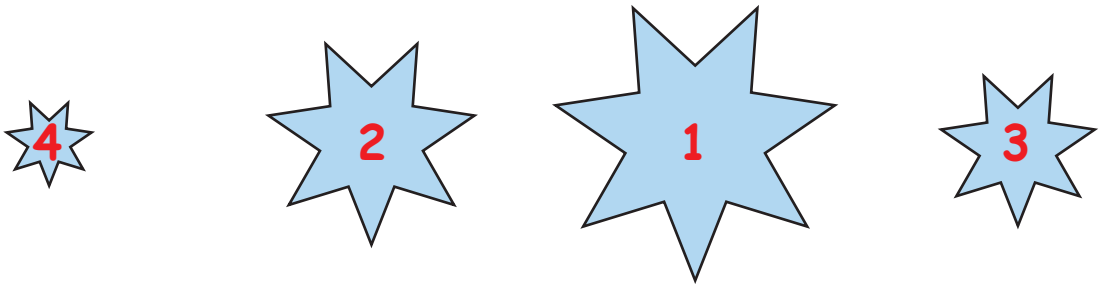

3)

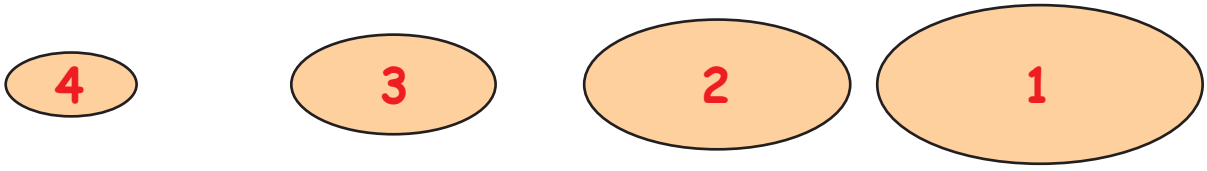

4)

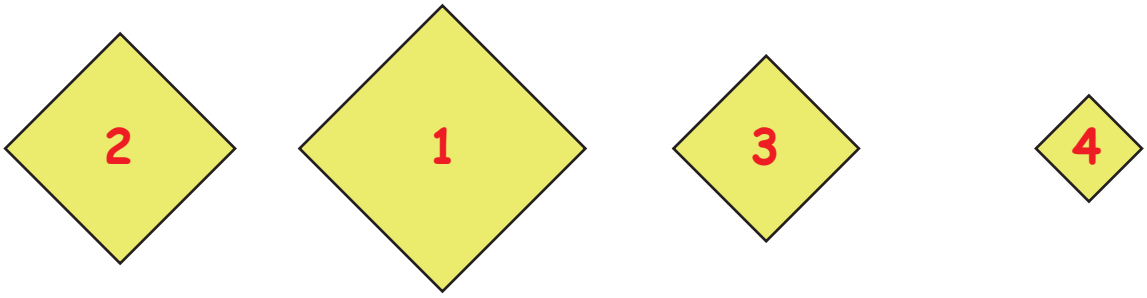

5)

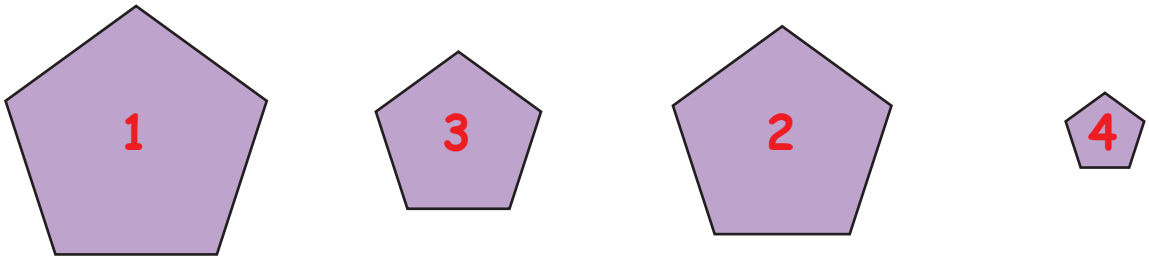